Nombre: _____ Fecha: _____

COMPARACIÓN DE FRACCIONES

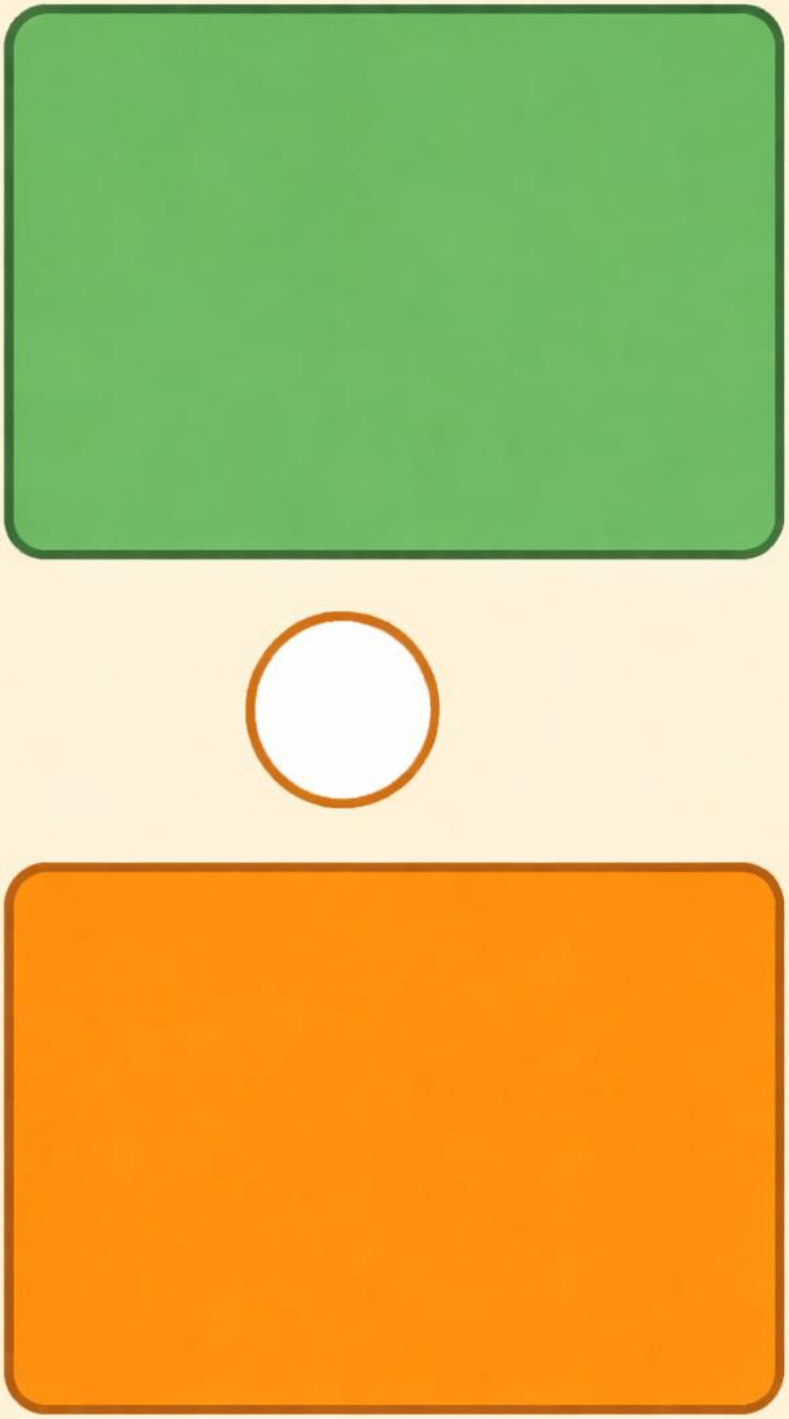

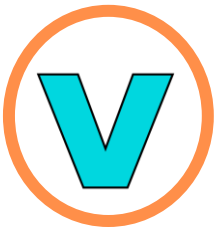

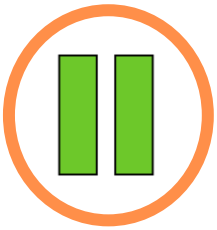

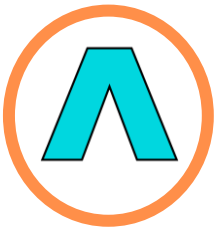

BY NC ND

Fracciones

Nombre: _____ Fecha: _____

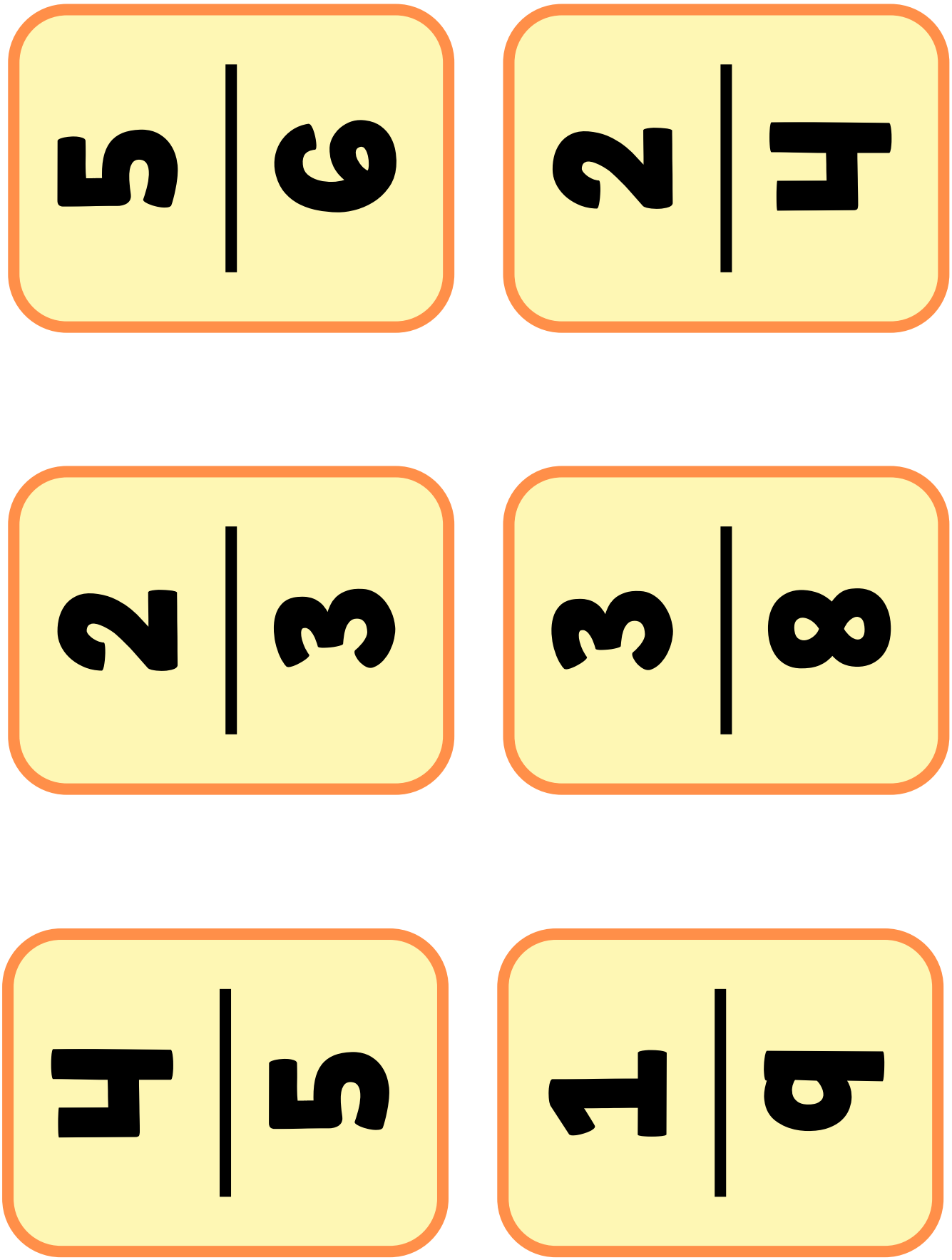

María Olivares Ciudad Real

www.RECURSOSEP.com

CC BY NC ND

Fracciones

Nombre: _____ Fecha: _____

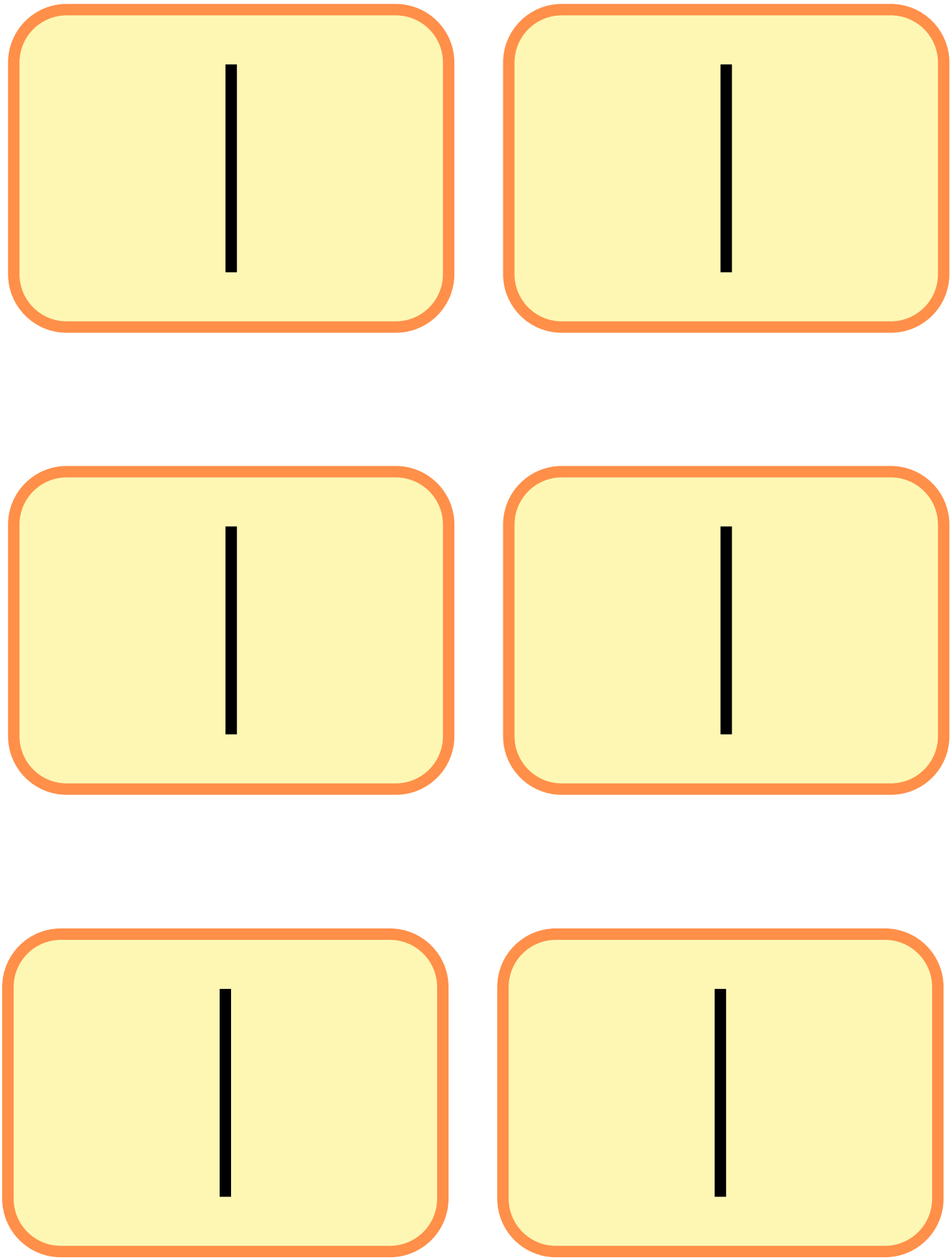

María Olivares Ciudad Real

www.RECURSOSEP.com

BY NC ND

Fracciones

Nombre: _____ Fecha: _____

4	3
2	6
3	6
2	5
7	6
5	8

María Olivares Ciudad Real

www.RECURSOSEP.com

CC BY NC ND

Fracciones

Nombre: _____ Fecha: _____

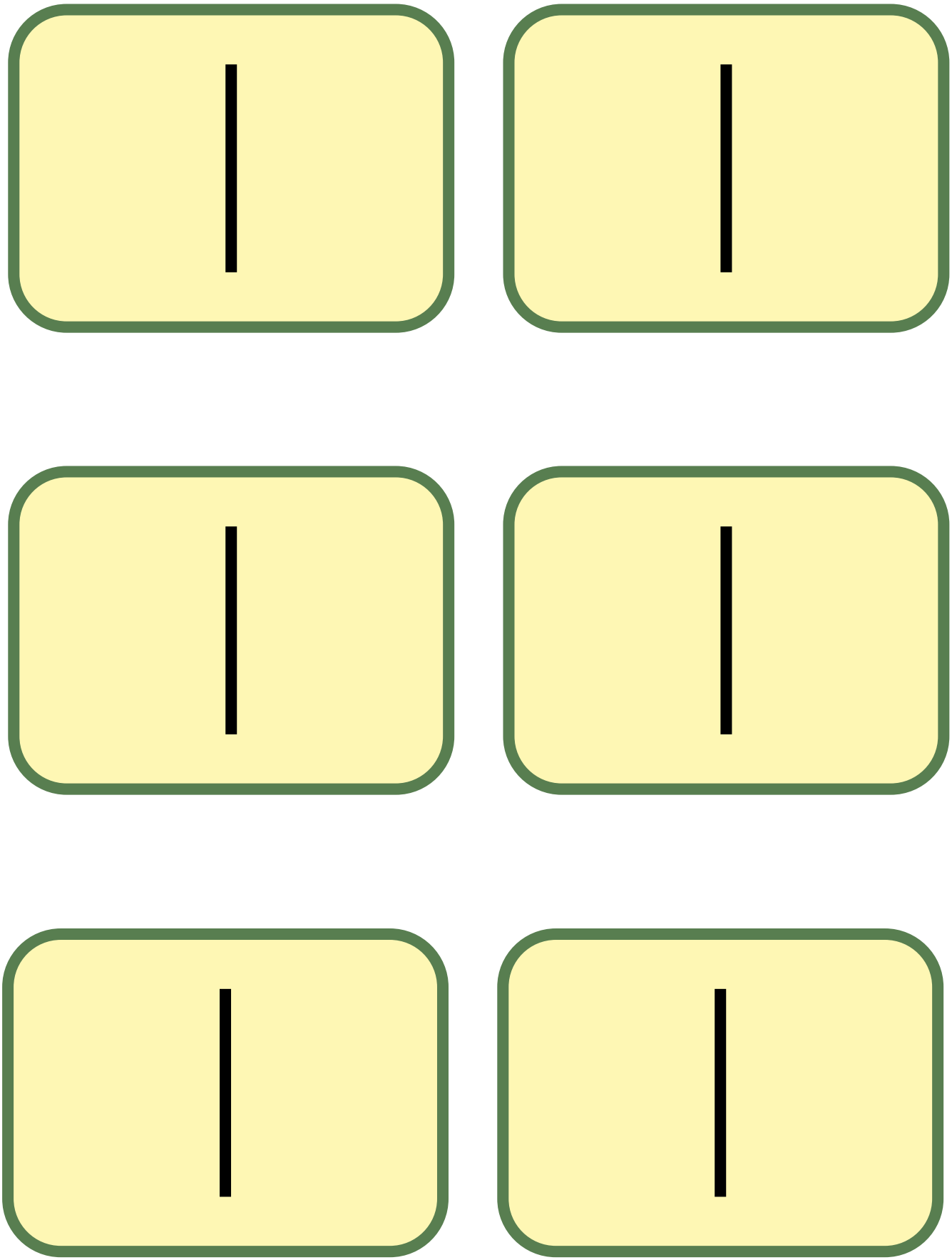

María Olivares Ciudad Real

www.RECURSOSEP.com

BY NC ND