Nombre: _____ Fecha: _____

CONTINÚA LAS SERIES

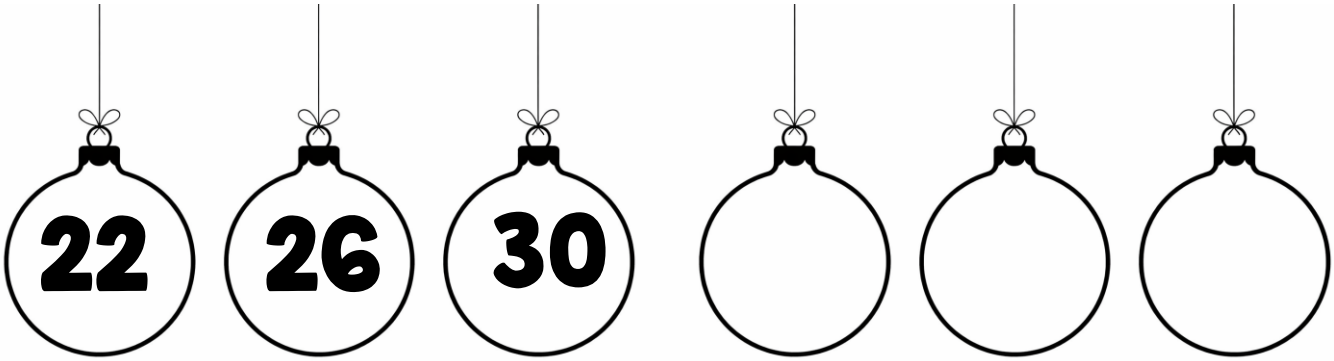

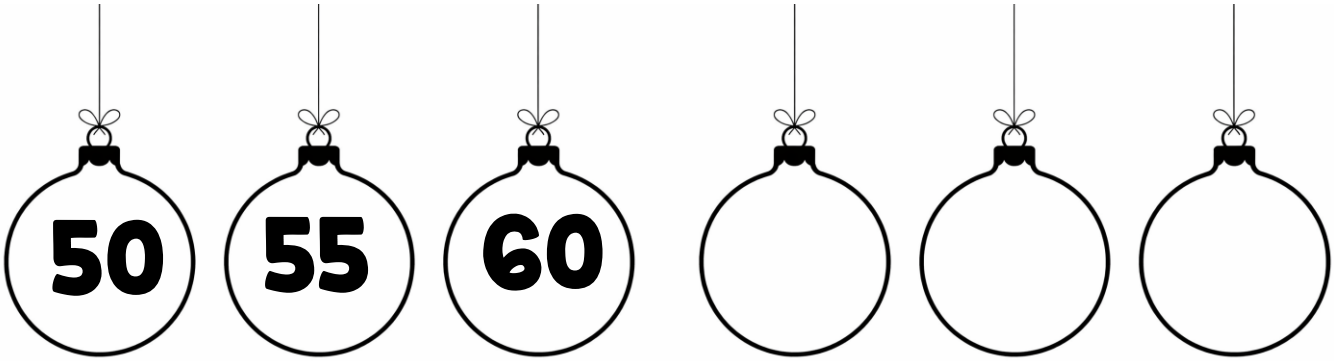

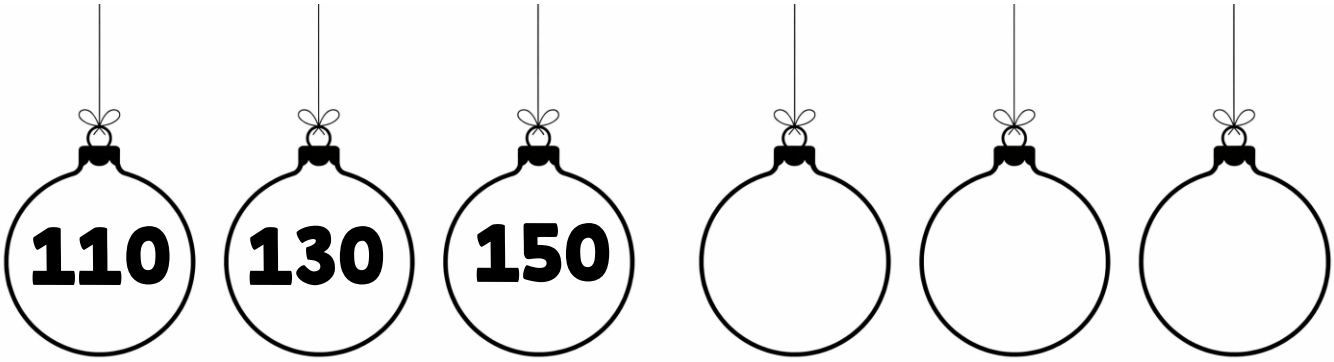

Imágenes de freepik

BY NC ND

Nombre: _____ Fecha: _____

COMPLETA LA PIRÁMIDE NUMÉRICA

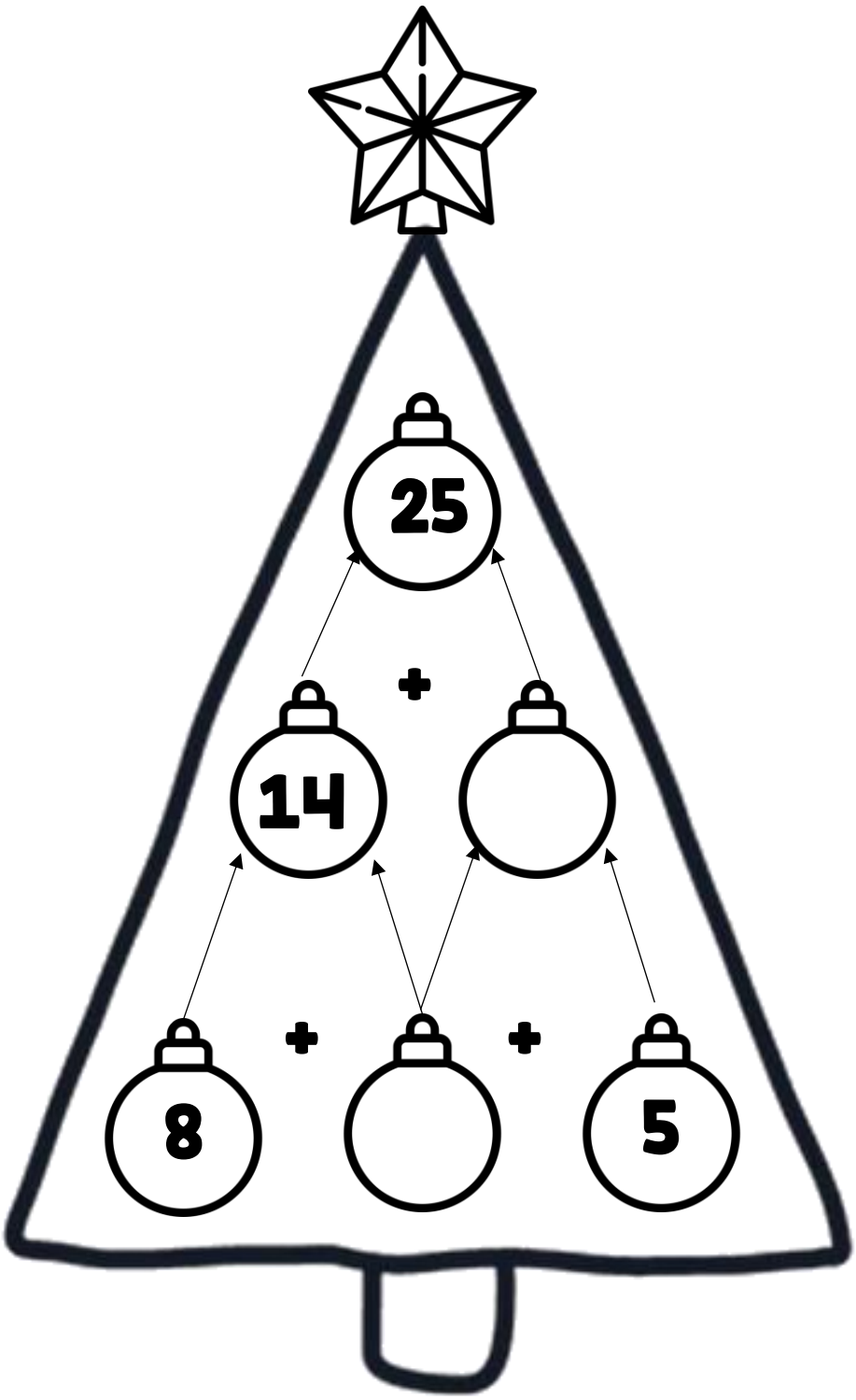

BY NC ND

Nombre: _____ Fecha: _____

RESUELVE

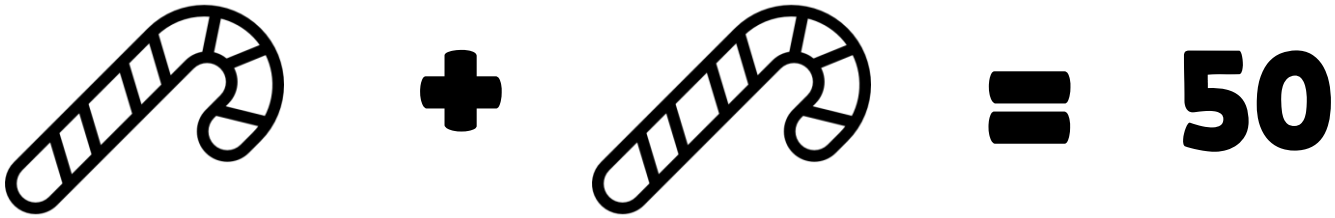

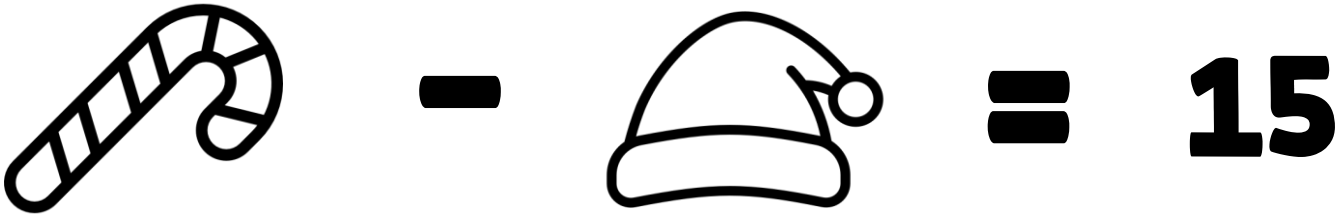

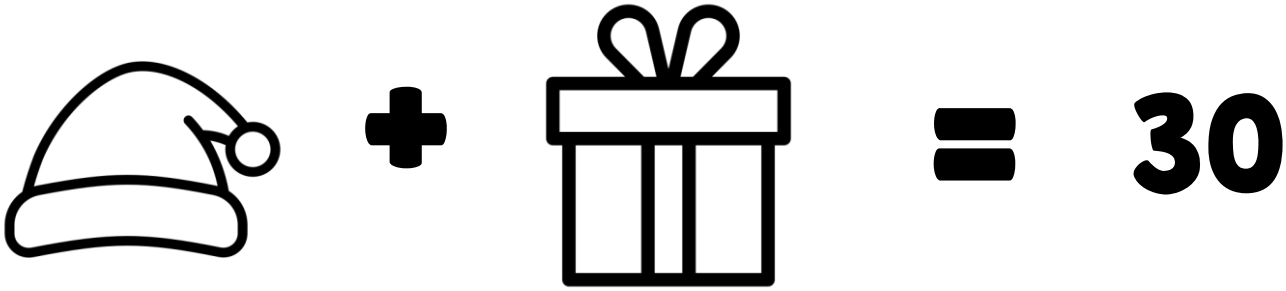

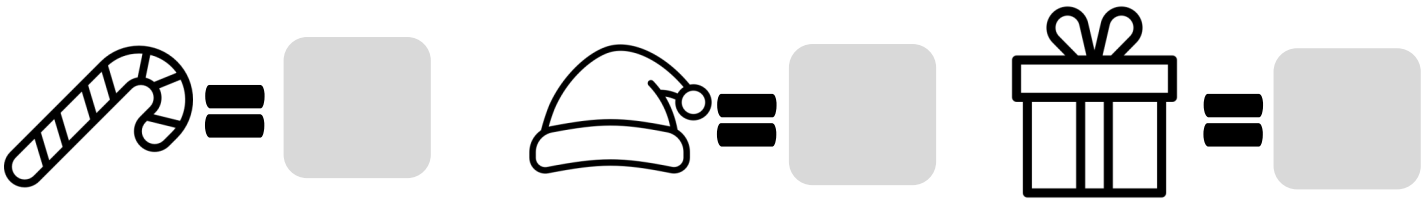

Imágenes de freepik

CC BY NC ND