Amigos del 10 (8)

Nombre y apellidos: .....

● Escribe la suma que representa cada situación.

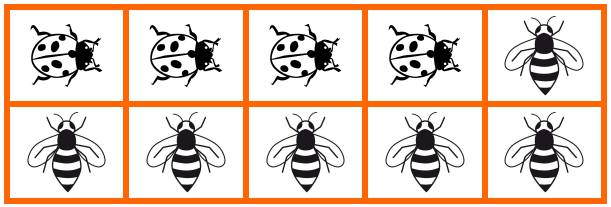

☐ + ☐ = ☐

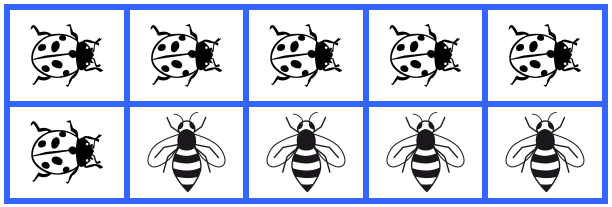

☐ + ☐ = ☐

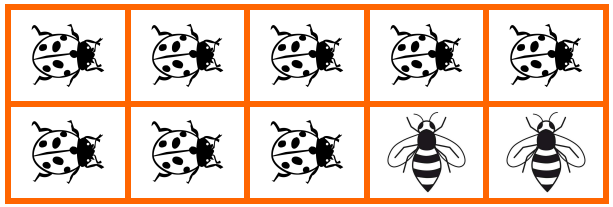

☐ + ☐ = ☐

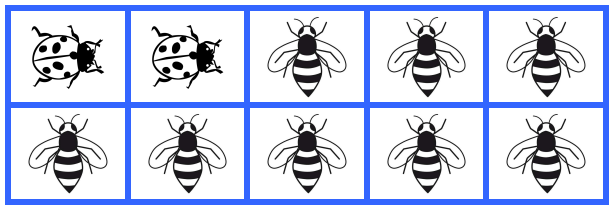

☐ + ☐ = ☐

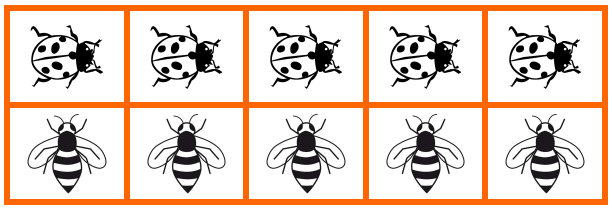

☐ + ☐ = ☐

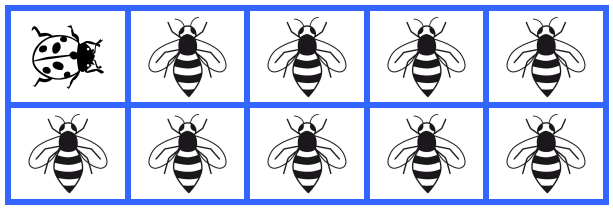

☐ + ☐ = ☐

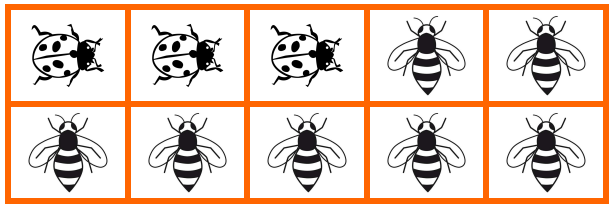

☐ + ☐ = ☐

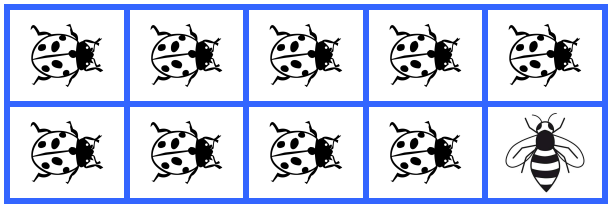

☐ + ☐ = ☐

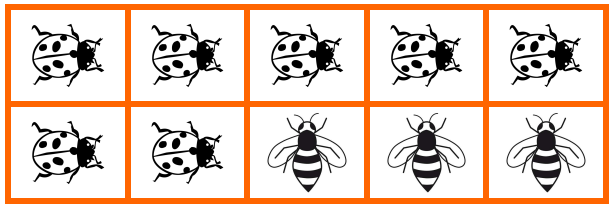

☐ + ☐ = ☐

© RECURSOSEP 2017. Método ABN. Material fotocopiable autorizado.
Autor pictogramas: Sergio Palao ● **Procedencia**: ARASAAC ● **Licencia**: CC (BY-NC-SA)