FICHA 20

Nombre y apellidos: .....

Coloca y suma.

24 + 17 | 36 + 18 | 45 + 5 | 12 + 29

Coloca y resta.

35 – 27 | 45 – 16 | 58 – 49 | 52 – 28

Completa.

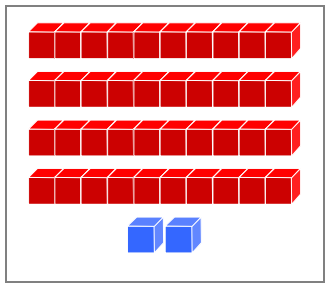

–

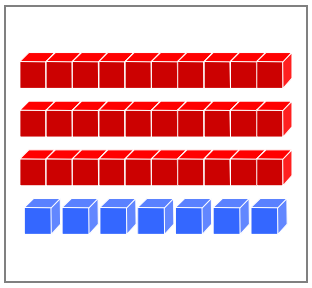

=

___ D y ___ U | ___ D y ___ U | ___ D y ___ U

© RECURSOSEP 2017. Matemáticas, 1.º de Primaria. Material fotocopiable autorizado.