FICHA 18

Nombre y apellidos: .....

Coloca y suma.

34 + 25

27 + 11

15 + 23

43 + 12

Coloca y resta.

35 – 12

53 – 43

47 – 45

59 – 47

Completa.

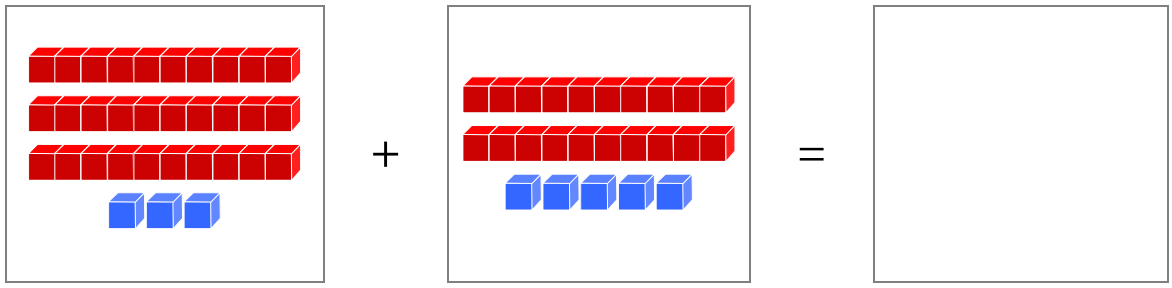

___ D y ___ U

___ D y ___ U

___ D y ___ U

© RECURSOSEP 2017. Matemáticas, 1.º de Primaria. Material fotocopiable autorizado.